Sabaragamu Province Teaching Exam 2023

IQ and Aptitude Tests

Released free for your information.

Join Daminda Dissanayake Education Center account to get our latest question papers and information today.

Lecturer and Writer

Daminda Dissanayake

071-8101600/ 071- 7779177

01.

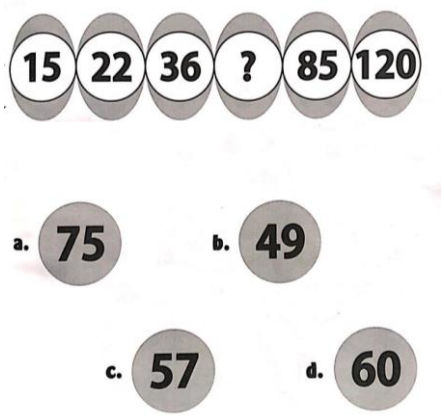

What comes next in this sequence?

02.

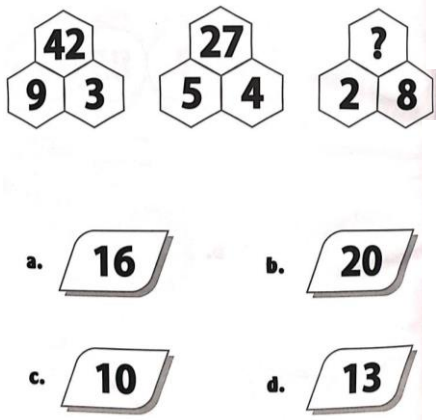

Find the missing sequence.

03.

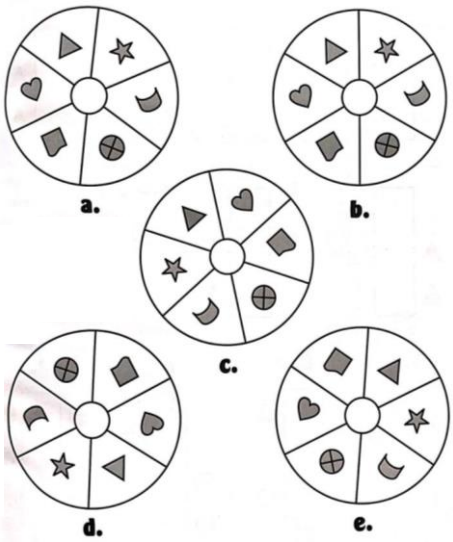

Which is the odd one out?

04.

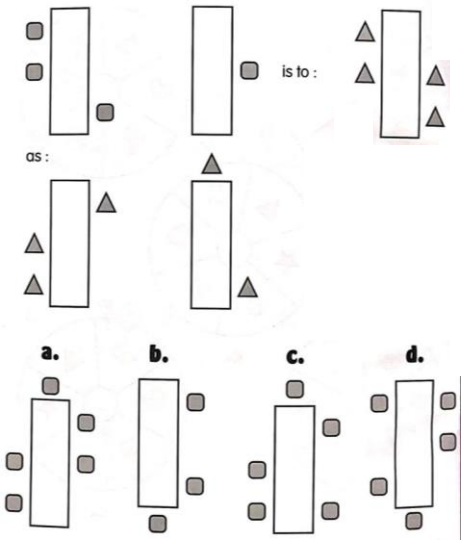

Find the missing section.

05.

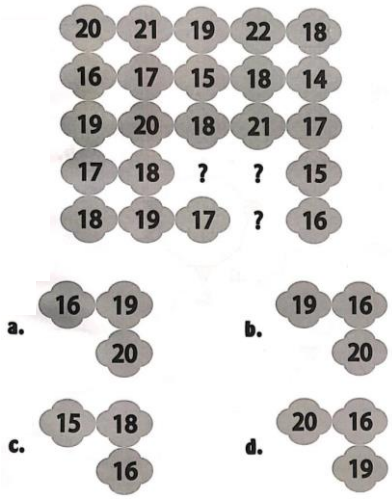

Find the missing section.

06.

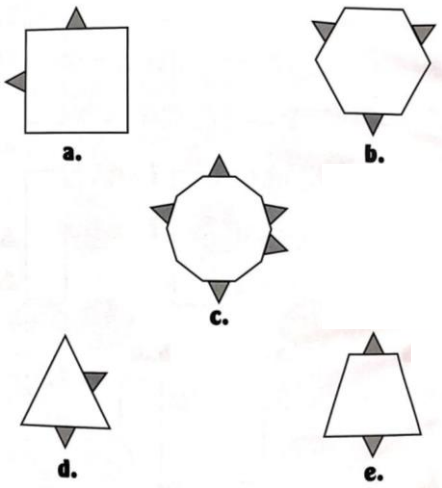

Which is the odd one out?

07.

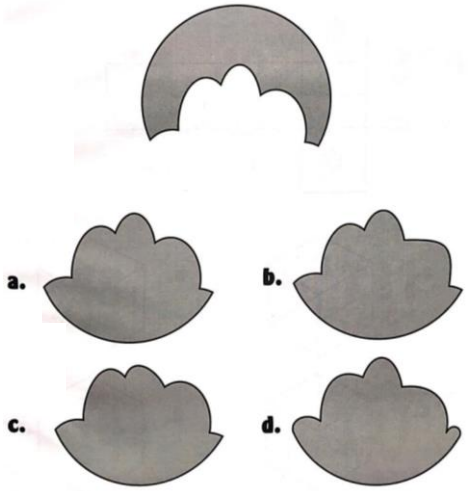

Which of the following completes the shape?

08.

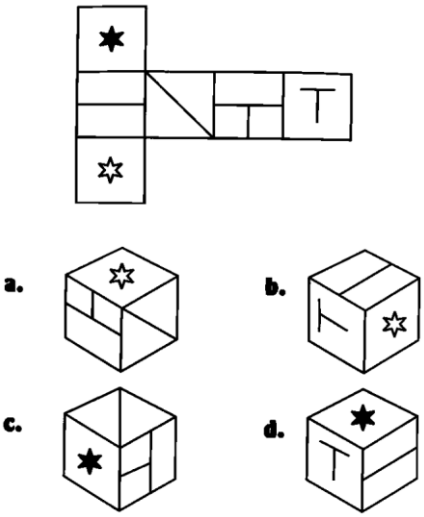

Which cube can be formed from this?

09.

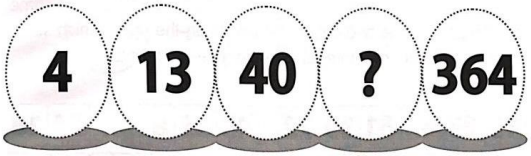

Find the missing sequence.

a. 53 b. 121

c. 182 d. 131

10.

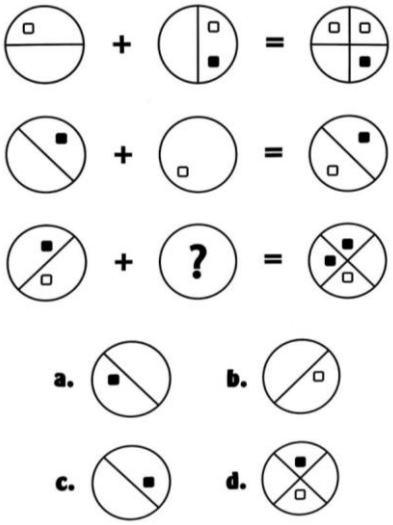

Find the missing pattern.

11.

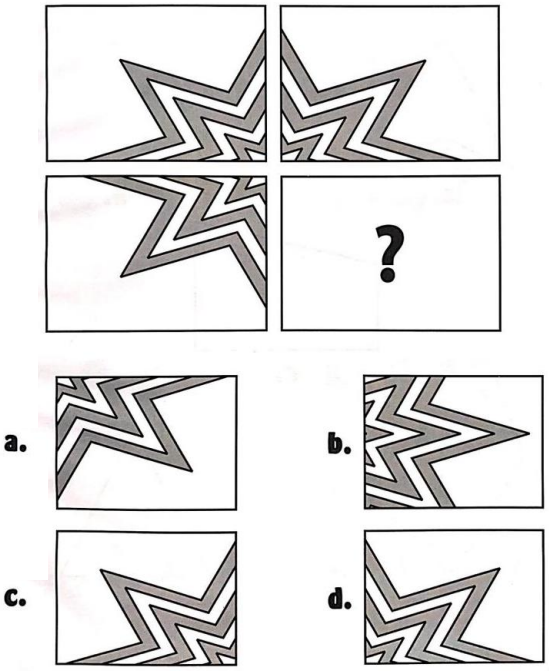

Find the missing pattern.

12.

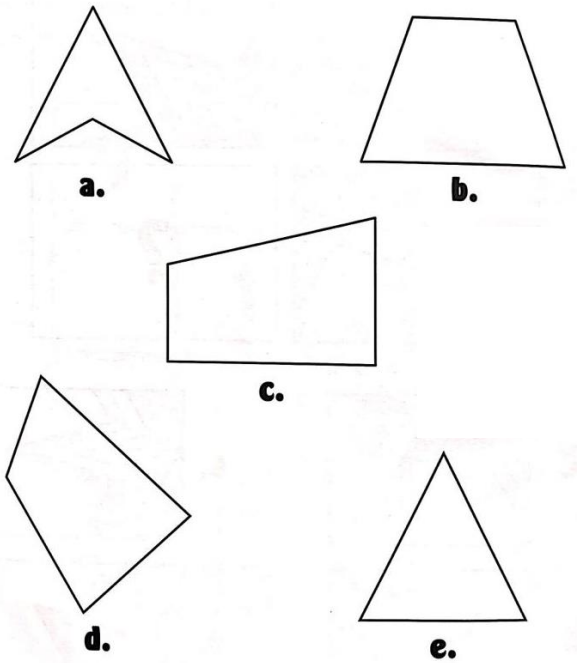

Which is the odd one out?

Released for free.

13. What comes next in this sequence?

14, 27, 14, 15, 16,

13, 14, 15, 11, 12, ? ?

a. **8, 9** b. **6, 11**

c. **13, 7** d. **14, 10**

14.

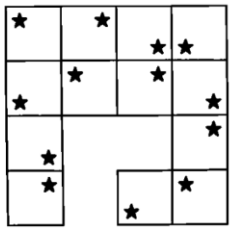

What comes next in this sequence?

a. 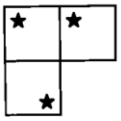

b. 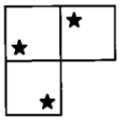

c. 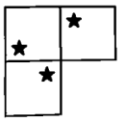

d. 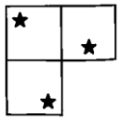

15. Find the missing sequence.

X W C D

V U E F ?

a. **S** b. **T**

c. **R** d. **Q**

16. Find the missing sequence.

8800 – 880 – 88

8.8 – 0.88 – ?

a. **8** b. **0.0088**

c. **0.088** d. **0.008**

17.

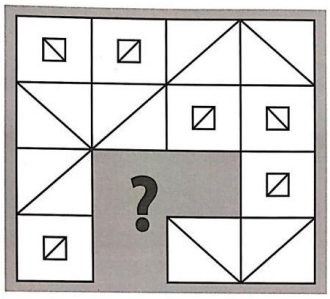

Which is the missing section?

a. 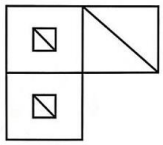

b. 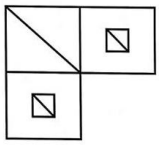

c. 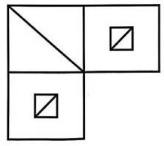

d. 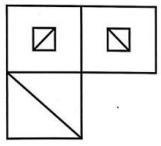

18. Find the missing sequence.

L T V

F H N

E ? W

a. **Z** b. **X**

c. **M** d. **I**

Released for free.

19.

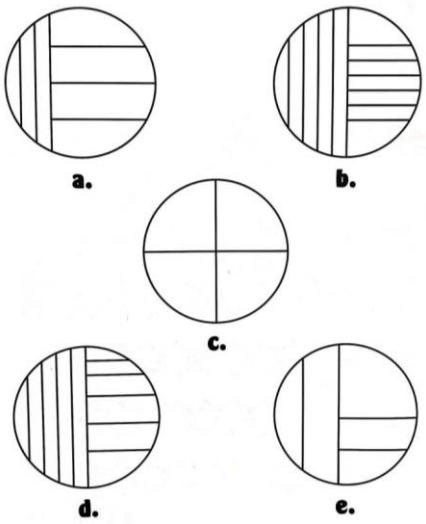

Which is odd one out?

20.

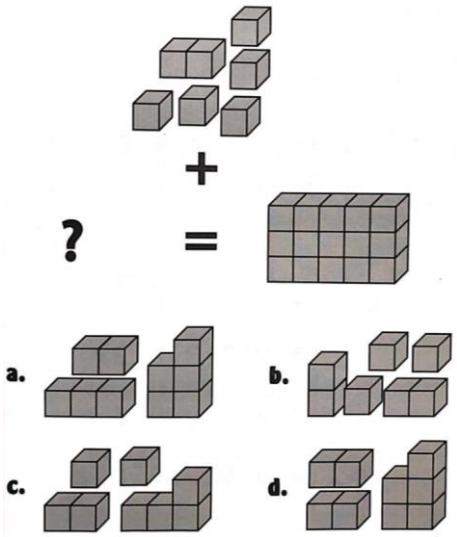

Which is the missing section?

21.

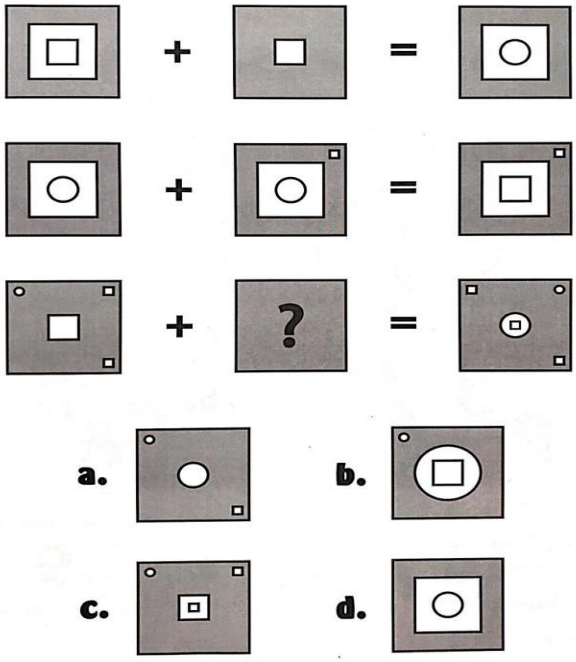

Find the missing pattern.

22.

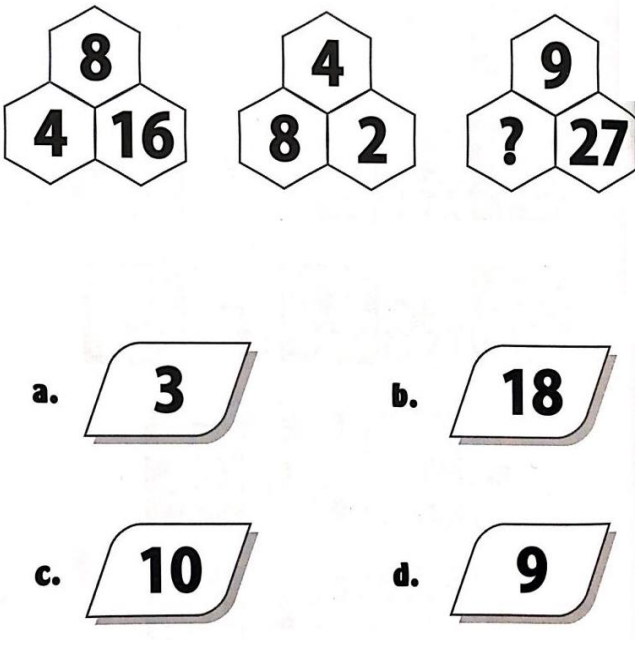

Find the missing sequence.

23.

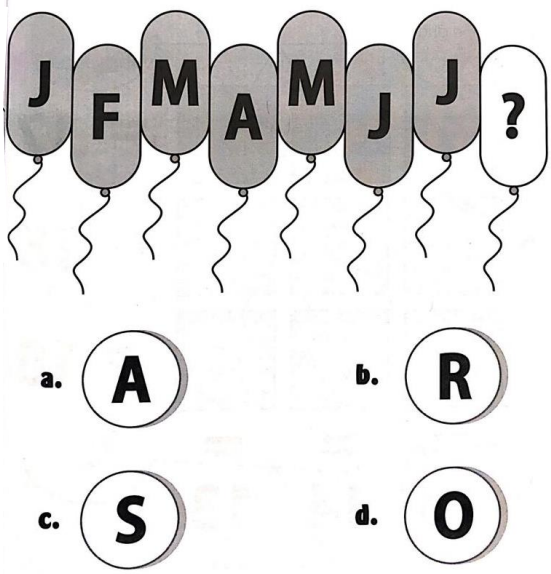

What comes next in this sequence.

24.

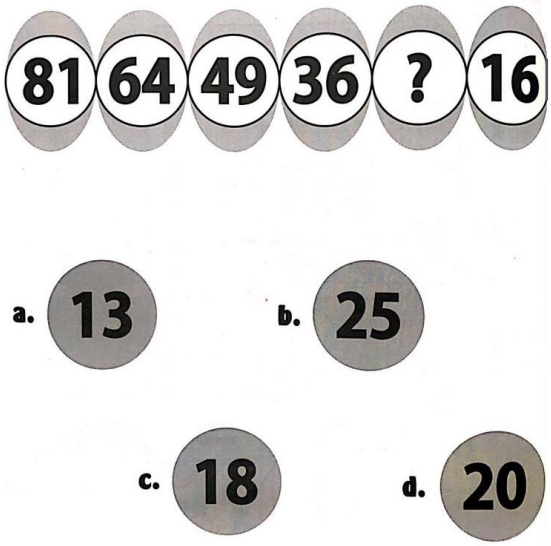

Find the missing sequence.

Released for free.

25.

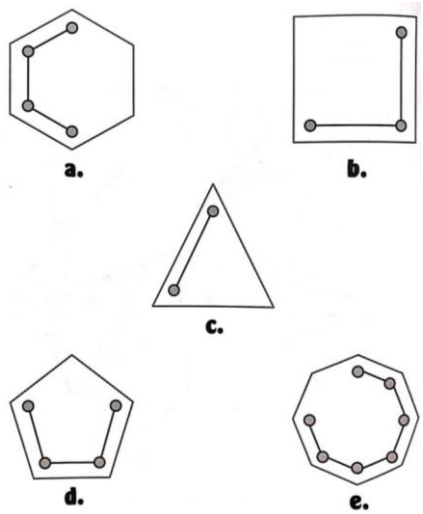

Which is the odd one out?

26.

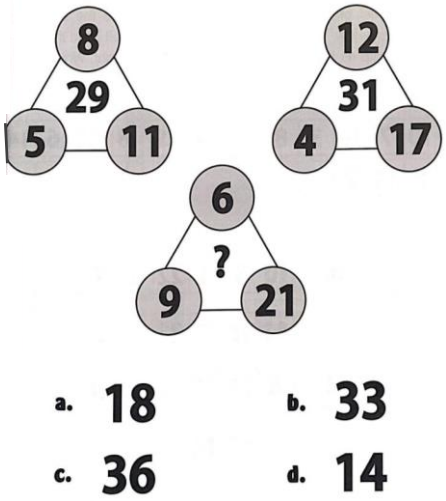

Find the missing sequence.

27.

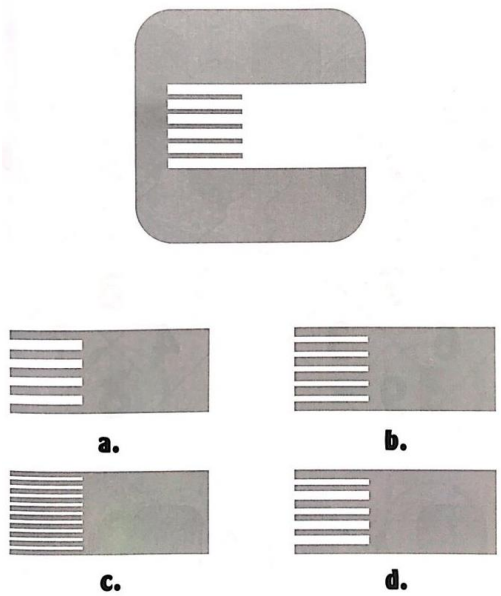

Which of the following completes the shape?

28.

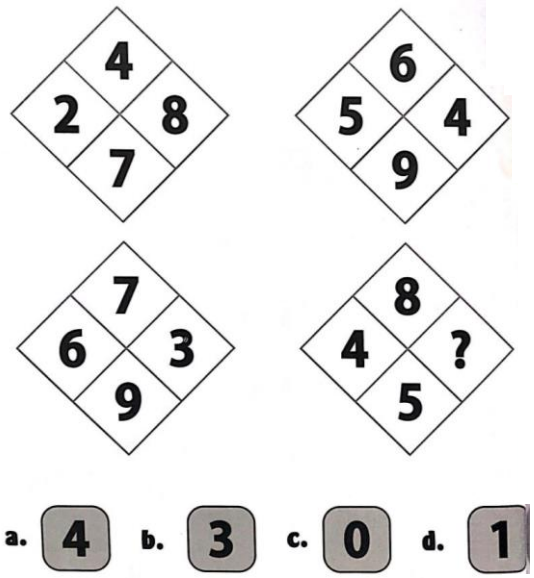

What comes next in this sequence?

29.

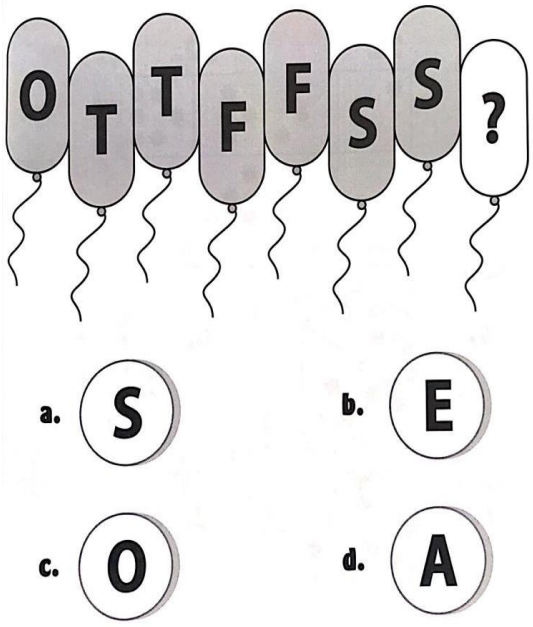

What comes next in sequence?

30.

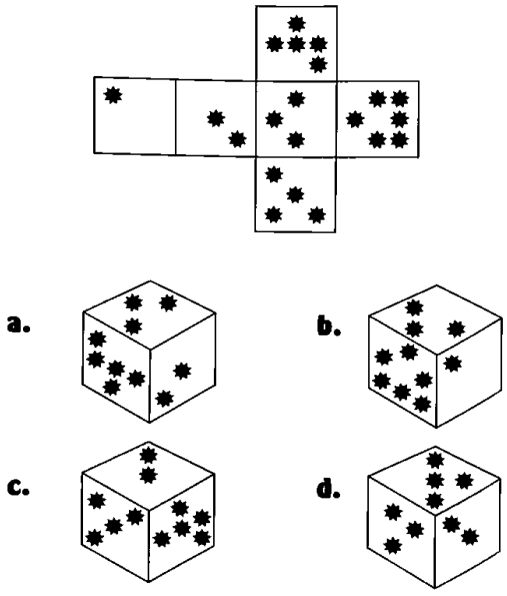

Which cube can be formed from this?

Released for free.

31.

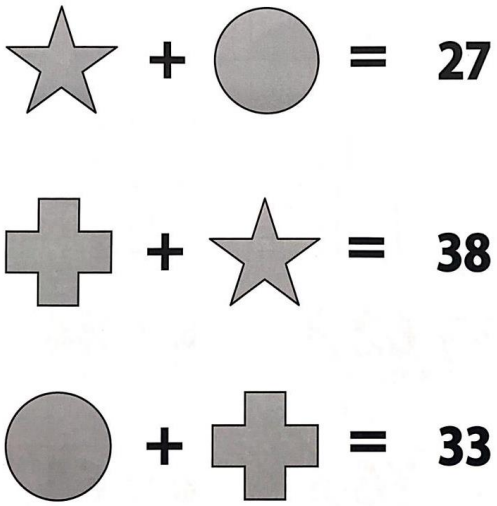

Find the value of the star, circle and plus.

32.

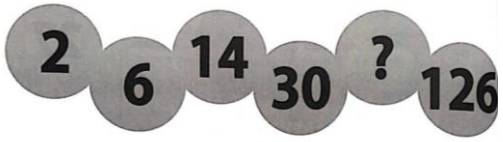

Find the missing sequence.

a. 62 b. 84

c. 76 d. 64

33.

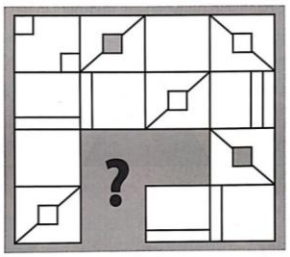

Which is the missing section?

a. b.

c. d.

34.

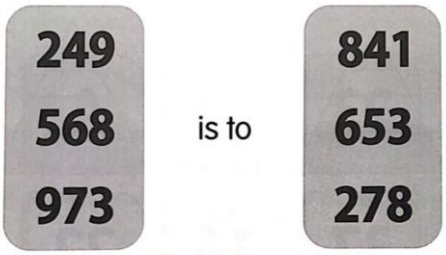

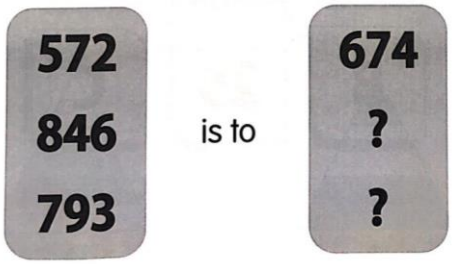

Find the missing sequence.

35.

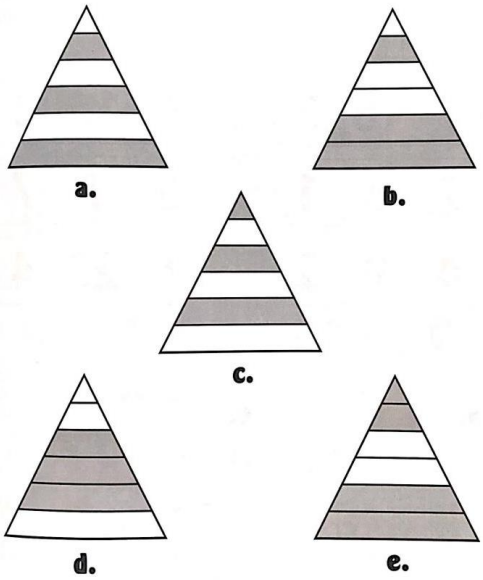

Which is the odd one out?

36.

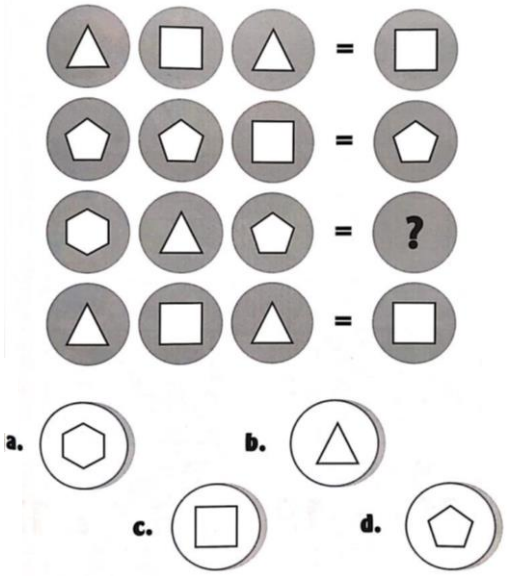

Find the missing pattern.

Released for free.

37.

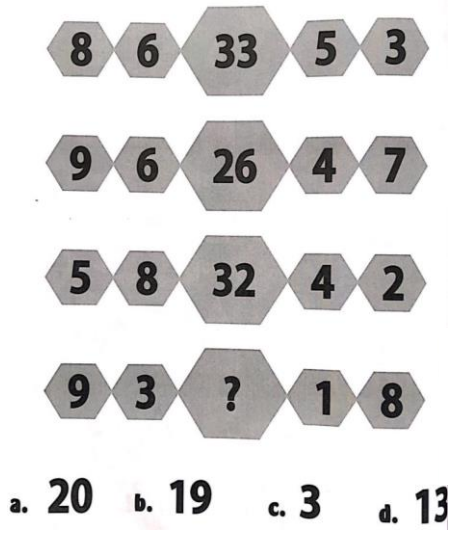

Find the missing sequence.

38.

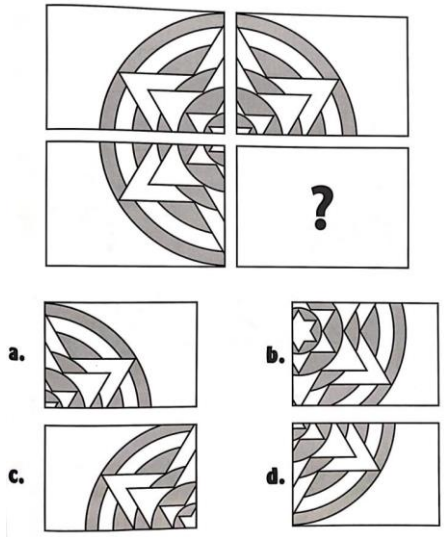

Find the missing pattern.

39.

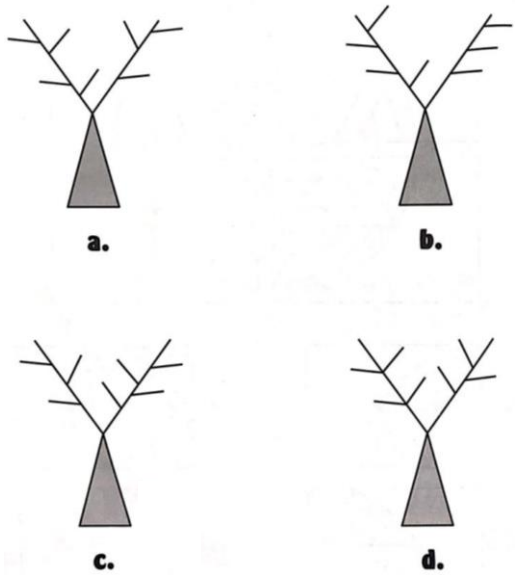

Which is the odd one out?

40.

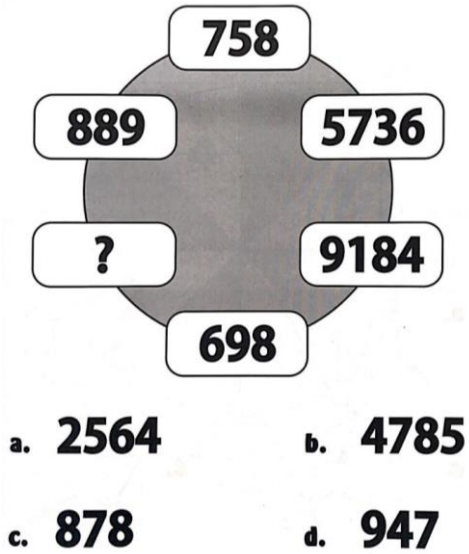

Find the missing sequence.

41.

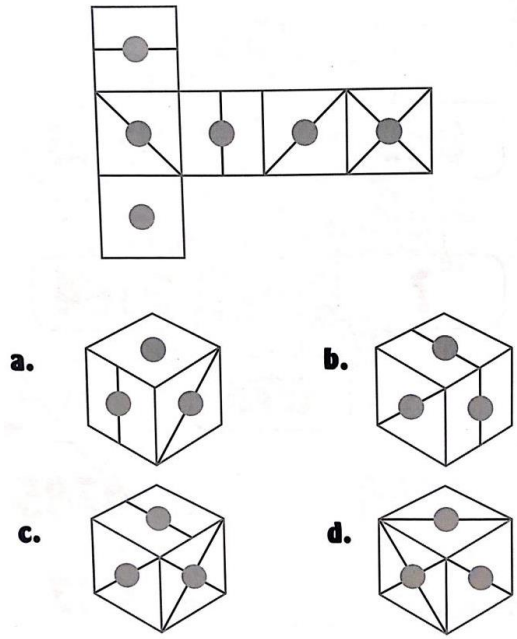

Which cube can be formed from this?

42.

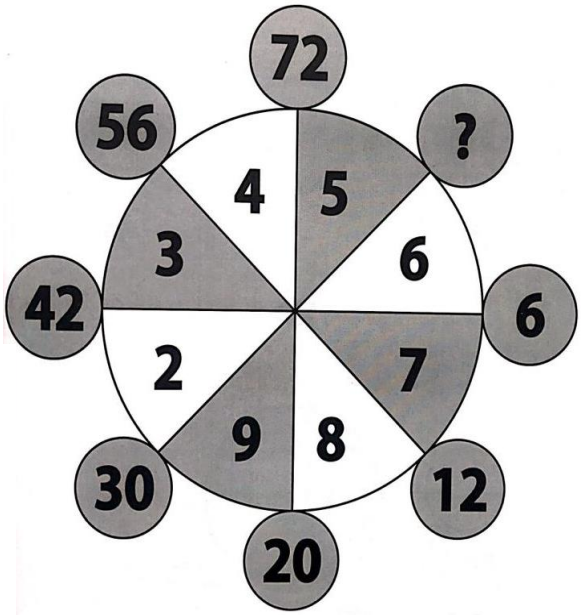

Find the missing sequence.

Released for free.

43.

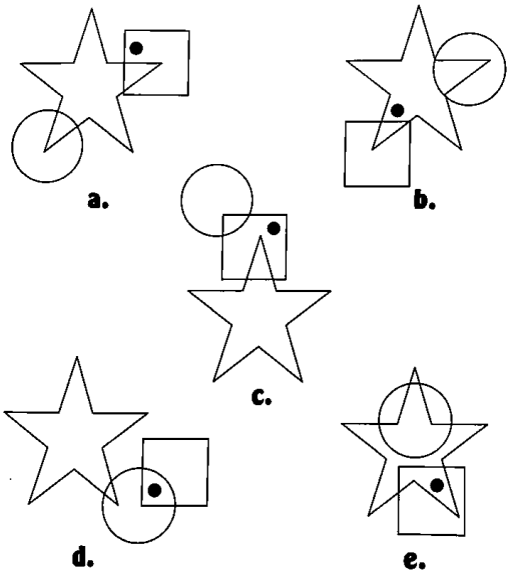

Which is the odd one out?

44.

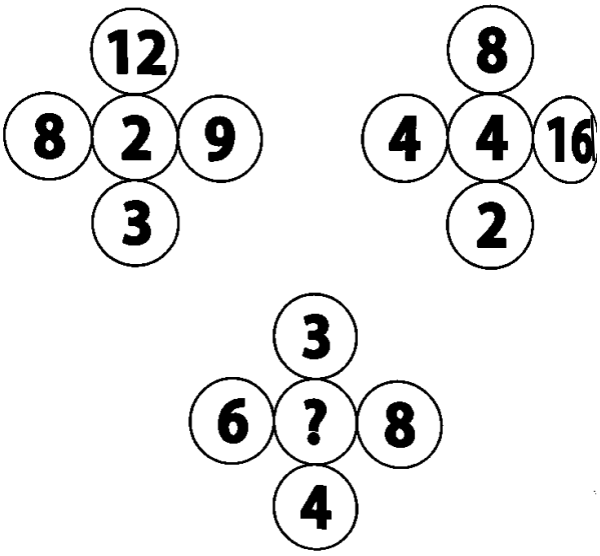

Which number replaces the question mark?

45.

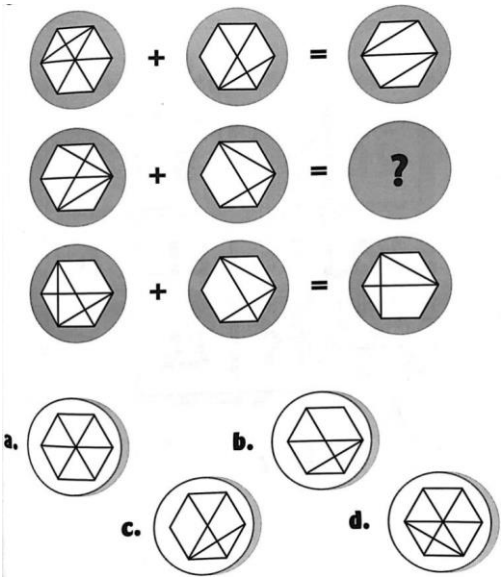

Find the missing pattern.

46. What comes next in this sequence?

5	2	4	1
1	8	14	19
4	13	35	68
6	23	71	?

a. 54 b. 174

c. 147 d. 83

47.

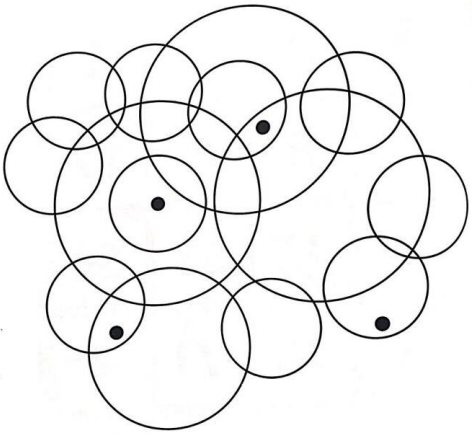

How many circles contain a black dot?

a. 4 b. 8

c. 7 d. 9

48.

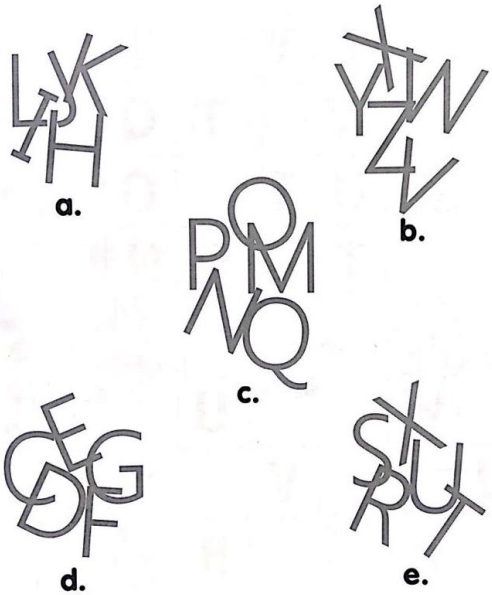

Which is the odd one out?

Released for free.

49.

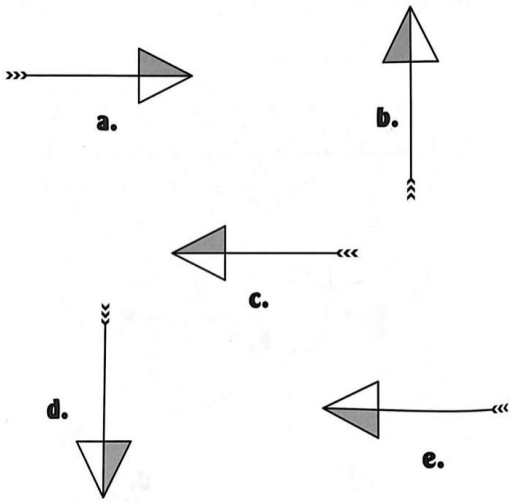

Which is the odd one out?

50.

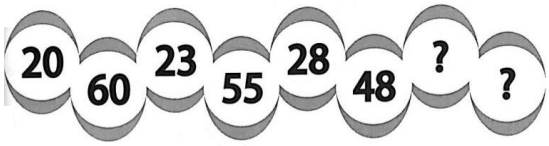

What comes next in this sequence?

a. 35, 39 b. 45, 36

c. 32, 49 d. 39, 35

51.

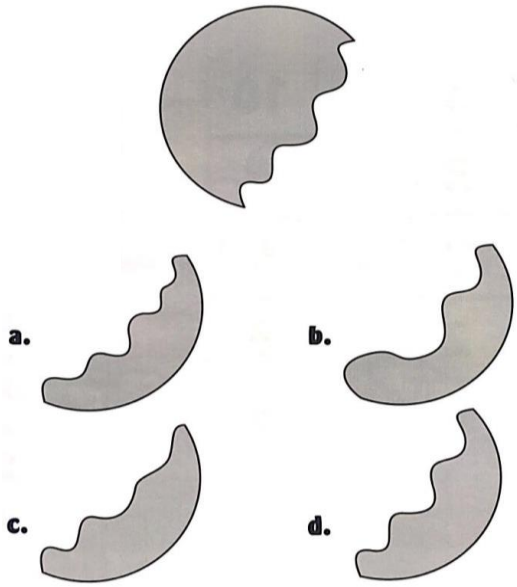

Which of the following completes the shape?

52.

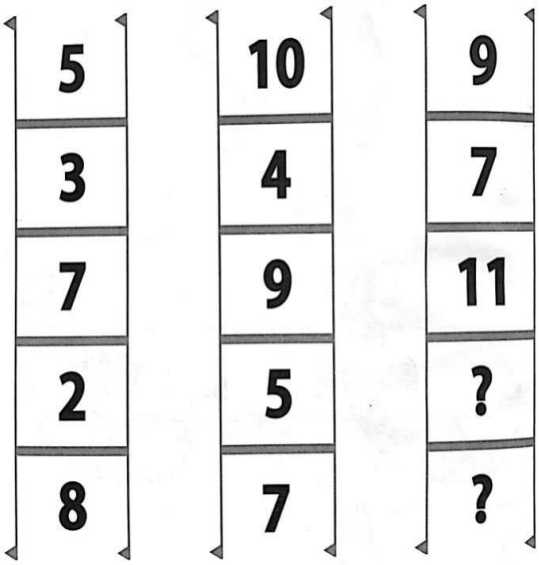

What comes next in this sequence?

53.

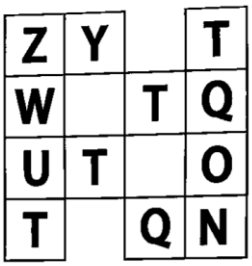

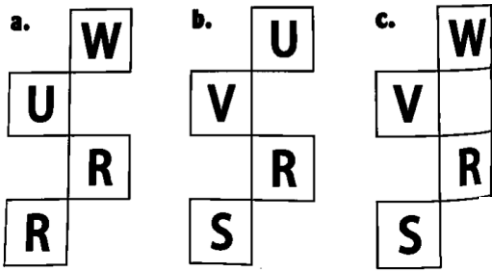

What letters are missing in the sequence?

54.

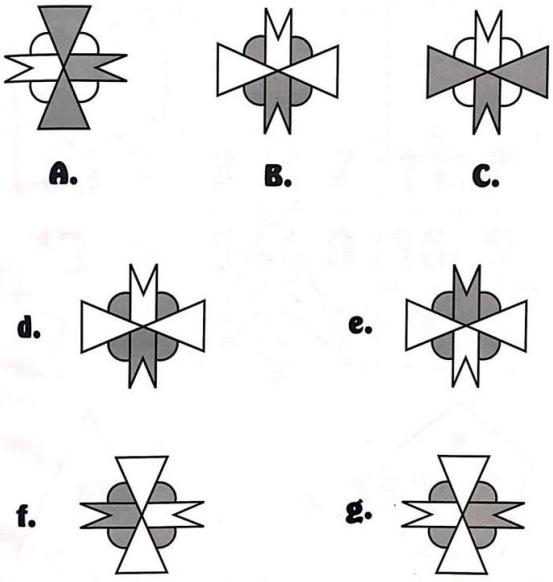

A is to B as C is to?

Released for free.

55.

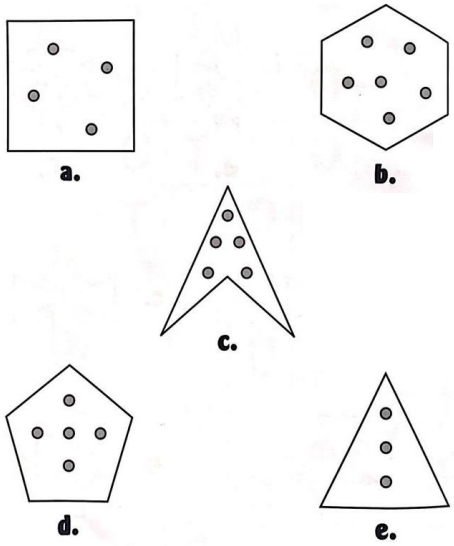

Which is odd one out?

56.

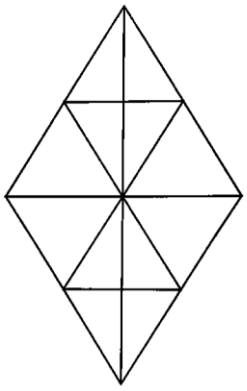

How many triangles are there in this diagram?

a. 25 b. 27

c. 17 d. 28

57.

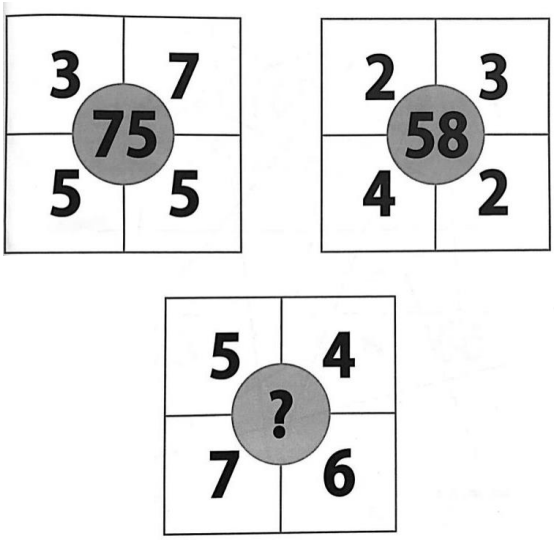

What number is missing in the sequence?

58.

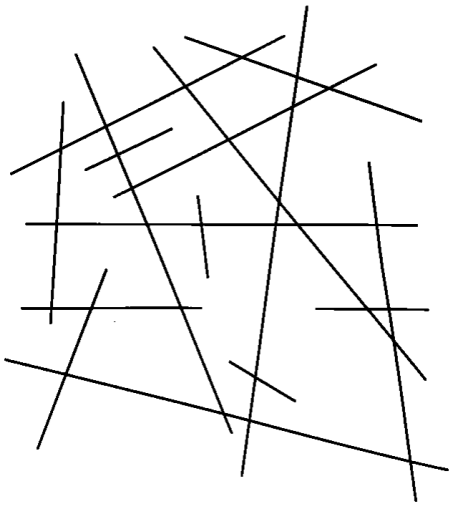

How many lines appear below?

59.

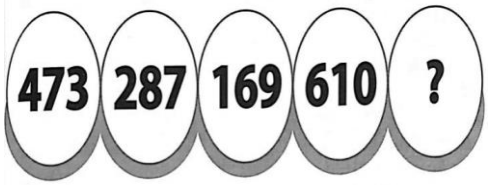

What comes next in this sequence?

a. 305 b. 66

c. 70 d. 503

60.

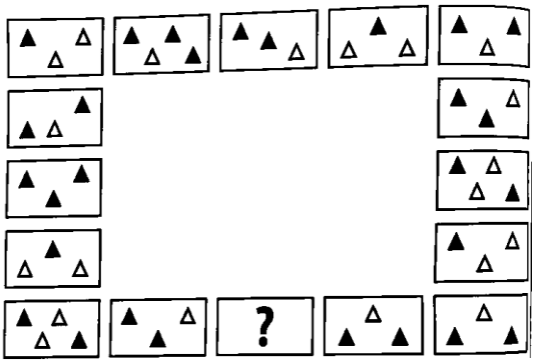

What comes in the missing section?

a. 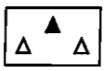 b. 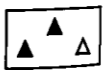

c. 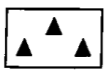 d. 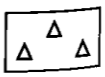

61.

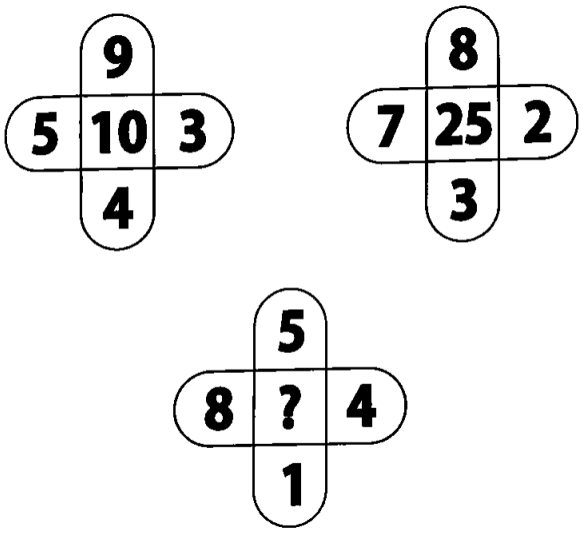

Which number replaces the question mark?

62.

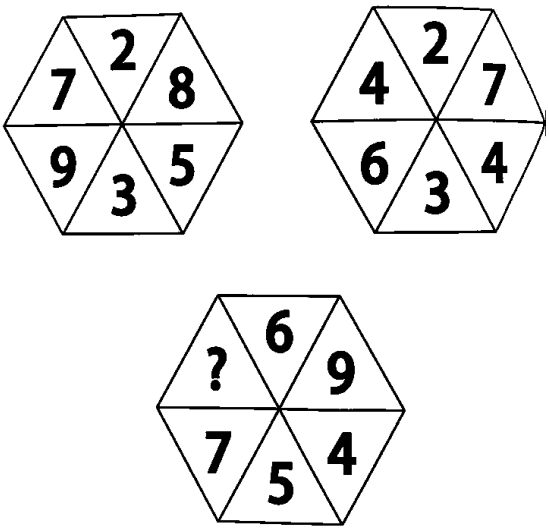

What number is missing in the sequence?

63.

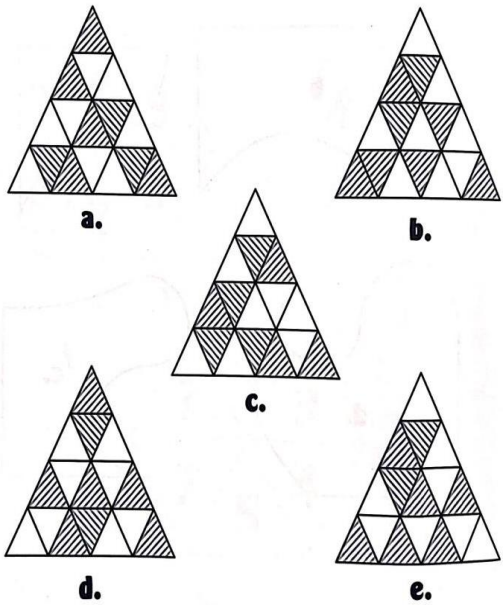

Which is the odd one out?

64.

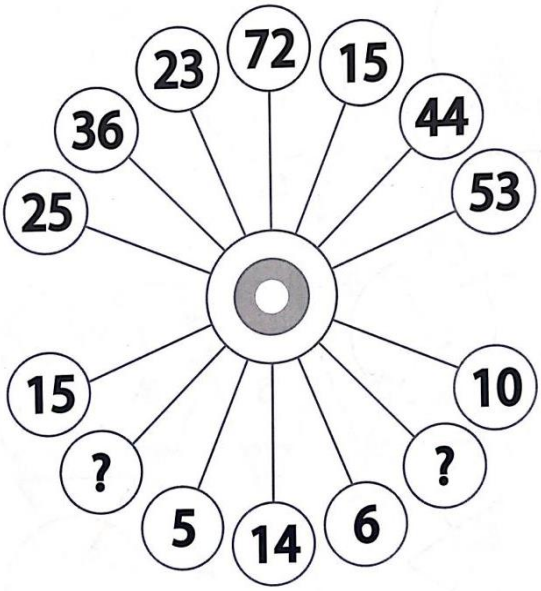

What numbers are missing in the sequence?

65.

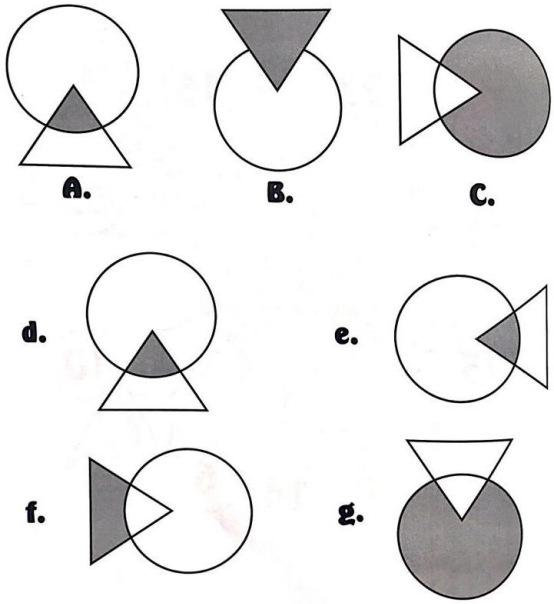

A is to B as C is to?

66.

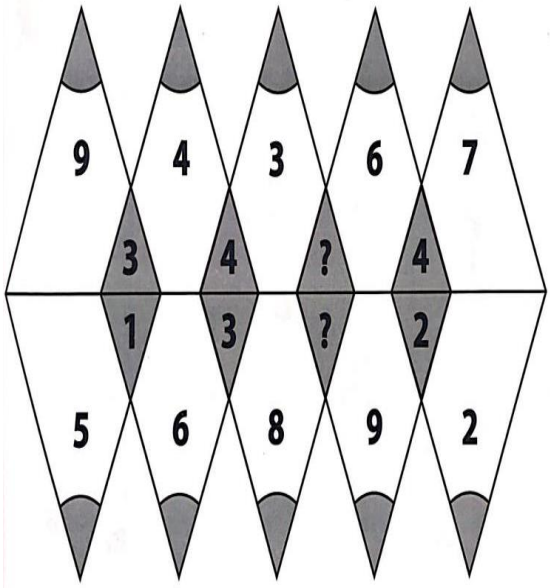

What numbers are missing in the sequence?

67.

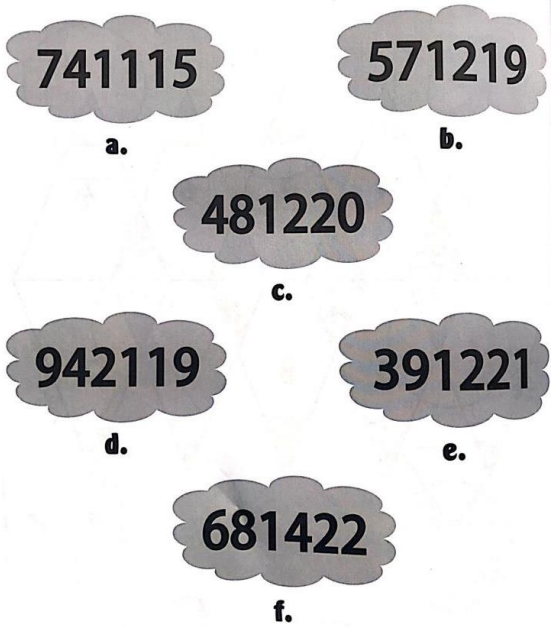

Which is odd one out?

68.

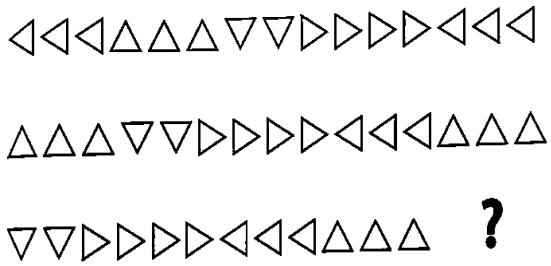

Find the missing pattern.

a. ▽▽▽ b. ▷▷▷

c. ◁◁◁ d. △△△

69.

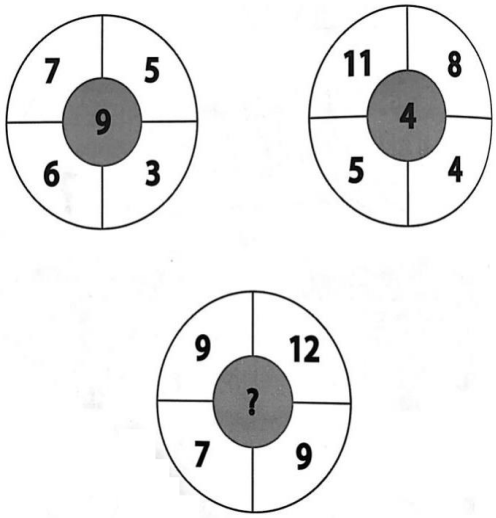

What number is missing in the sequence?

70.

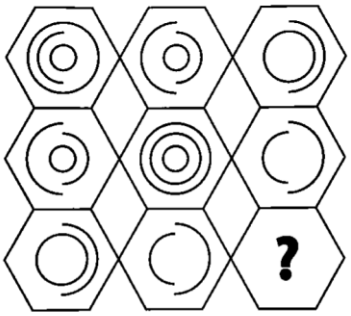

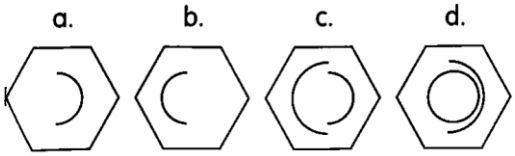

Find the missing pattern.

71.

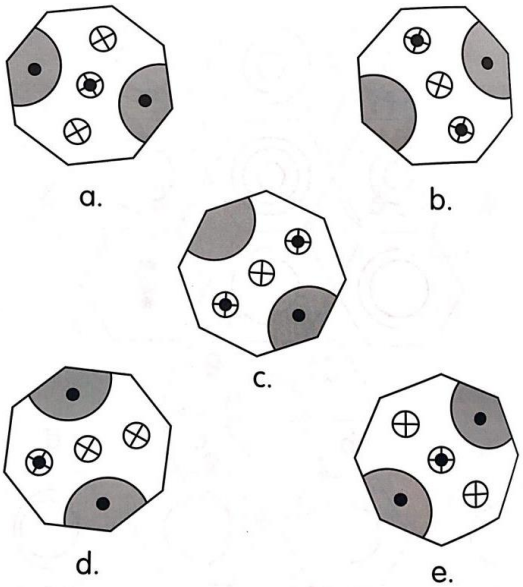

Which is the odd one out?

72. What comes next in this sequence?

8257 is to 157

6324 is to 105

5862 is to 714

9723 is to ?

a. 165 b. 129

c. 378 d. 912

Released for free.

73. What comes next in this sequence?

The top set of six numbers has a relationship to the set of six numbers below. The two sets of six boxes on the left have the same relationship as the two sets of six boxes on the right. Which set of numbers should therefore replace the question marks?

15	23	47	51	39	72	43	95	82	67	54	18
6	5	11	6	12	9	?	?	?	?	?	?

a. 12 45 16 42 20 8

b. 1 4 6 1 1 7

c. 7 14 10 13 9 9

d. 21 97 91 33 77 09

74. Find the missing sequence

Insert the remaining numbers from 1 to 9 in the grid so that adding the numbers across and down gives the column and row numbers outside the grid.

9			= 19
	1		= 11
		6	= 15
= 21	= 13	= 11	

75.

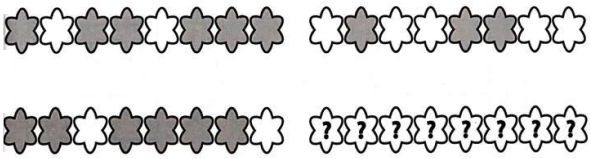

Which set of diagrams below should replace the question marks?

a. 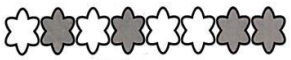

b. 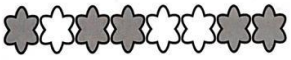

c. 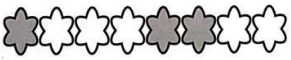

d. 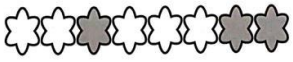

76.

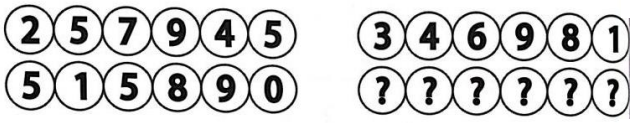

What comes next in this sequence?

The top set of six numbers has a relationship to the set of six numbers below. The two sets of six boxes on the left have the same relationship as the two sets of six boxes on the right. Which set of numbers should therefore replace the question marks?

a. 5 2 0 4 7 2

b. 6 9 3 9 6 2

c. 7 2 4 0 8 3

d. 6 0 4 9 2 6

77.

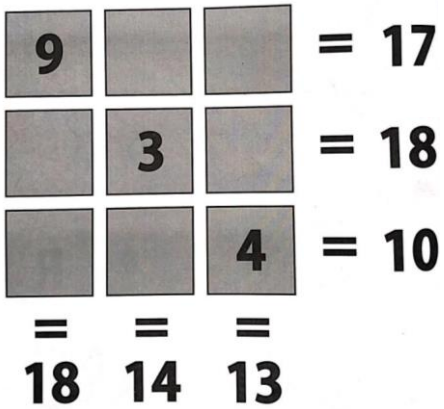

Find the missing sequence.

Insert the remaining numbers from 1 to 9 in the grid so that adding the numbers across and down gives the column and row numbers outside the grid.

78.

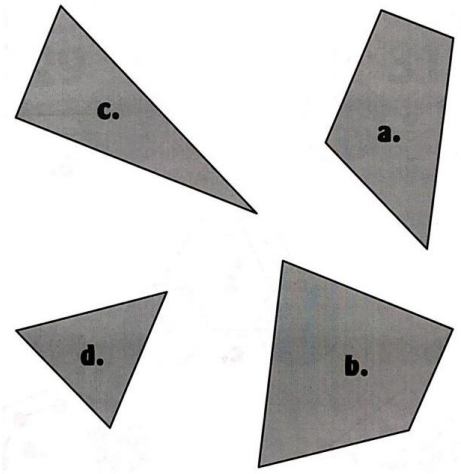

Arrange the pieces so that they form a perfect square when fitted together?

79.

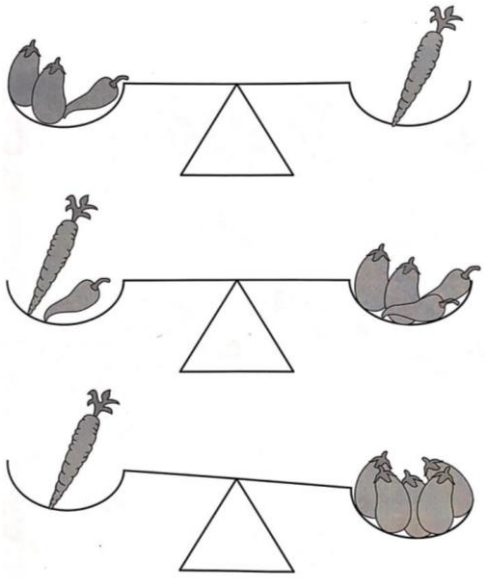

What one vegetable will balance the final set of scales?

80. What comes next in this sequence?

The top set of six numbers has a relationship to the set of six numbers below. The two sets of six boxes on the left have the same relationship as the two sets of six boxes on the right. Which set of numbers should therefore replace the question marks?

10	7	14	3	8	2	22	9	8	11	6	14
5	14	7	6	4	1	?	?	?	?	?	?

a. 10 3 4 22 3 7

b. 11 18 4 22 3 7

c. 4 18 16 2 3 5

d. 44 18 16 22 12 28

81.

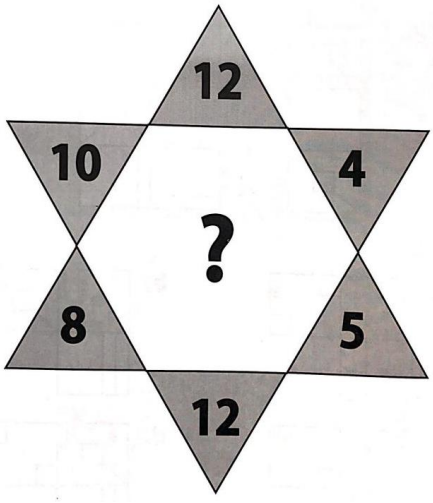

Find the missing sequence.

Examine the relationship between the numbers in the star to discover the value?

82.

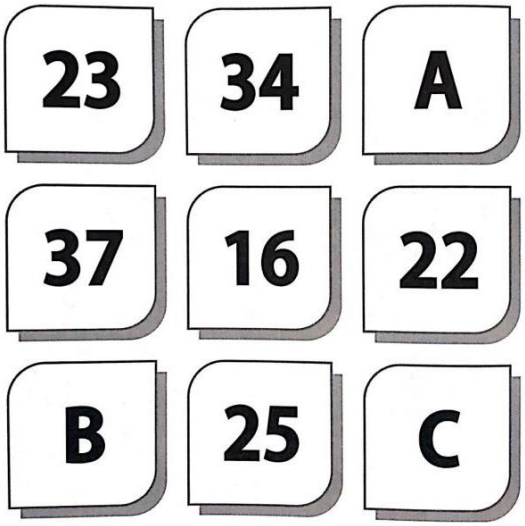

Puzzle over the sequence below to determine the true value of A, B and C.

83.

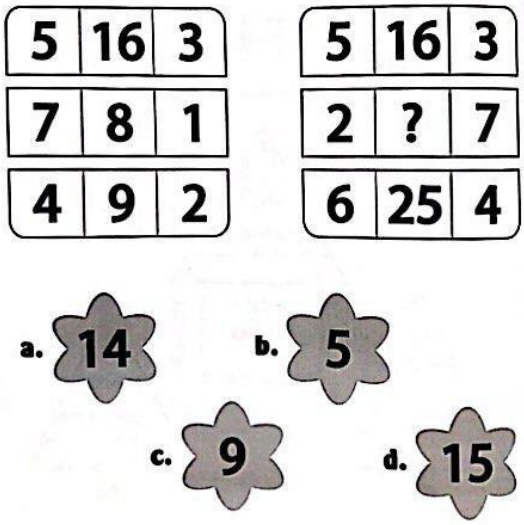

Find the missing sequence.

Each set of nine numbers relates to the other in a certain way. Work out the logic behind the numbers in the left-hand box in order to determine which number is missing from the right-hand box.

84.

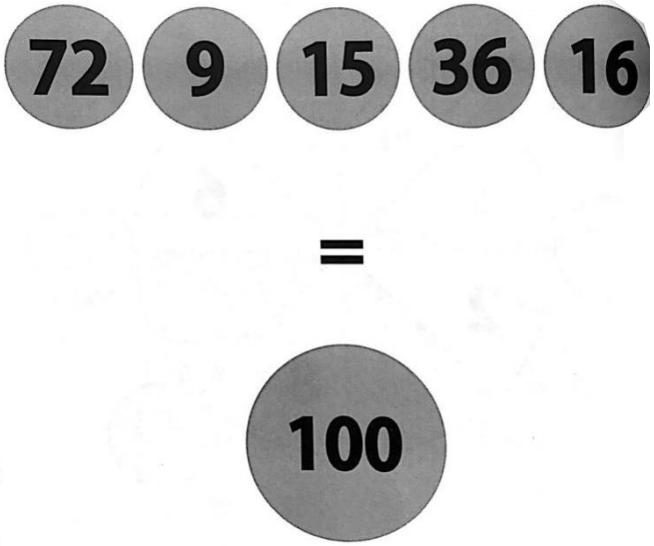

All the mathematical symbols have been omitted from this sum. See if you can replace them.

85.

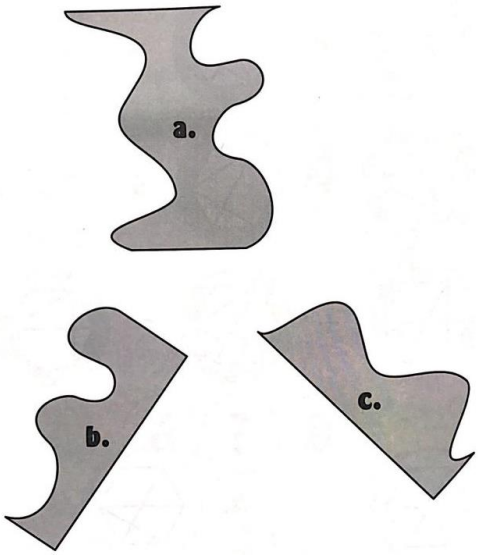

Arrange the pieces so that they form a perfect square when fitted together?

86.

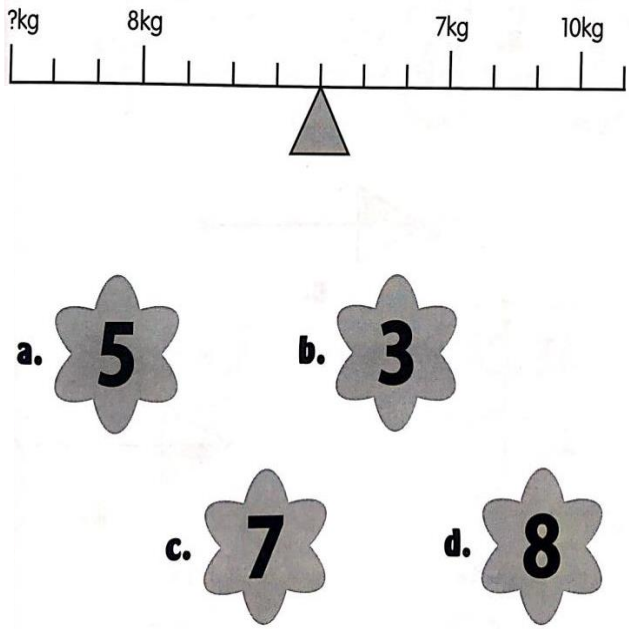

Find the missing sequence.

What weight will replace the question mark and balance the scale?

87.

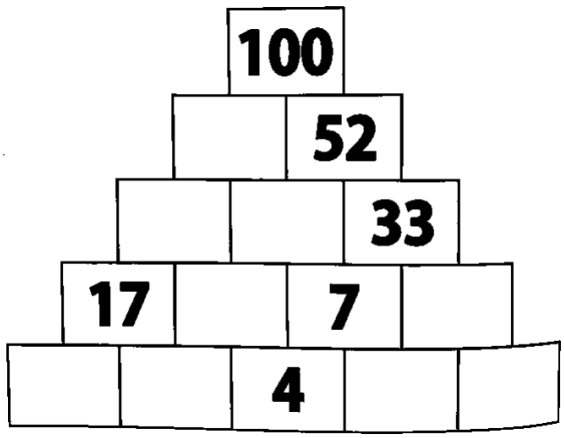

Given that each block is the total of the two blocks below, fill in the boxes.

Released for free.

88. What number is missing in the sequence?

The number in each set of nine relate to each other in a certain way. Work out the logic behind the numbers in the left-hand box in order to determine which number is missing from the right-hand

8	3	7		7	11	?
13	6	5		8	16	9
7	3	4		5	9	8

a. 10 b. 15

c. 14 d. 11

89.

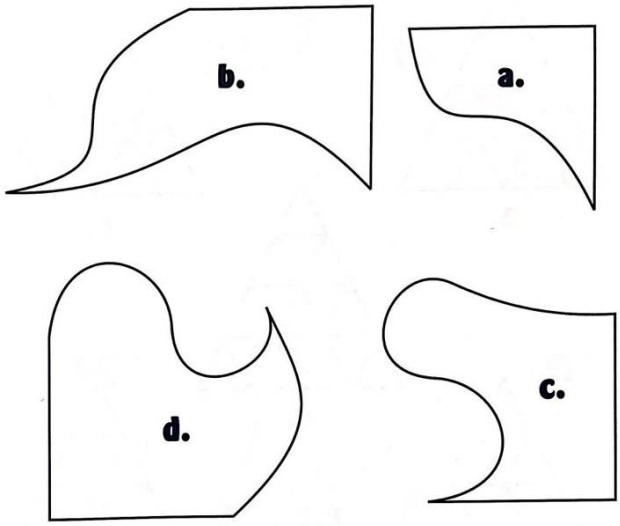

Arrange the pieces so that they form a perfect square when fitted together?

උසස් පෙළ කලා,වාණිජ විද්‍යා ගණිත උපාධිධාරීන් සඳහා

වයඹ පළාත් උපාධි ගුරු

II වන අදියර

හඳුන්වාදීමේ දේශනය

හවස 6.00ට

සම්පූර්ණයෙන්ම නොමිලේ

ඔක් 27 සිකුරාදා හවස 6.00ට

සජීව පන්ති සහභාගි නොවිය හැකි සිසුන්ට Recording පහසුකම ලබාදේ.

ඔක්: 29 ඉරිදා පෙ.ව 8.30 -12.00 IQ	ඔක්: 30 සඳුදා ප.ව 7.00 -10.00 GK	නොවැ: 02 බුහස්: ප.ව 7.00 -10.00 IQ	නොවැ: 06 සඳුදා ප.ව 7.00 -10.00 GK	නොවැ: 09 බුහස්: ප.ව 7.00 -10.00 IQ	නොවැ: 13 සඳුදා ප.ව 7.00 -10.00 GK
නොවැ: 16 බුහස්: ප.ව 7.00 -10.00 IQ	නොවැ: 20 සඳුදා ප.ව 7.00 -10.00 GK	නොවැ: 23 බුහස්: ප.ව 7.00 -10.00 IQ	නොවැ: 27 සඳුදා ප.ව 7.00 -10.00 GK	නොවැ: 30 බුහස්: ප.ව 7.00 -10.00 IQ	

ZOOM ONLINE

තාක්ෂණය ඔස්සේ සිදු කෙරේ

පන්ති ගාස්තුව රු 2300/-

දමින්ද දිසානායක අධ්‍යාපන කේන්ද්‍රය

Whatsapp message හා දුරකථන මඟින් විමසීම් සඳහා

076 79 15000
071 810 1600

ඇයදුම්පත් බාරගන්න දිනය 2023.11.13

සබරගමුව පළාත් උපාධි ගුරු විභාගය

අ.පො.ස උසස් පෙළ හා 13 වසරක අඛන්ඩ වැඩසටහන යටතේ වන විෂයන් සඳහා...
ප්‍රාථමික හා අ.පො.ස සාමාන්‍ය පෙළ විෂයන් සඳහා...

ඔක්: 15 ඉරිදා උදෑසන 9.00ට

ආරම්භක Online සම්මන්ත්‍රණය

සම්පූර්ණයෙන්ම නොමිලේ පැවැත්වේ

ඔක්: 17 අඟ: | ඔක්: 20 සිකු: | ඔක්: 22 ඉරිදා | ඔක්: 24 අඟ: | ඔක්: 27 සිකු: | ඔක්: 29 ඉරිදා | ඔක්: 31 අඟ:

රාත්‍රී 7.00 සිට රාත්‍රී 10.00 දක්වා

සජීවී පන්ති සහභාගි නොවිය හැකි සිසුන්ට Recording පහසුකම ලබාදේ

ඉහත දින සඳහා පන්ති ගාස්තුව රු 2000/-

දමින්ද දිසානායක අධ්‍යාපන කේන්ද්‍රය

Whatsapp message හා දුරකථන මඟින් විමසීම් සඳහා
076 79 15000
071 810 1600

විභාගය නොවැම්බර් 18 පැවැත්වේ.

දකුණු පළාත් 2023
උපාධිගුරු විභාගය

අයදුම්පත් යොමු කිරීමේ අවසාන දිනය 2023-10-24

විභාගය අරමුණු කරගත්
Speed Paper Class

ඔක්: 21 සෙන:	ඔක්: 22 බුරිදා	ඔක්: 22 ඉරිදා	ඔක්: 24 අඟ:	ඔක්: 26 බ්‍රහස්:	ඔක්: 28 සෙන:	ඔක්: 29 බුරිදා	ඔක්: 29 ඉරිදා	ඔක්: 31 අඟ:
පෙ.ව 8.30- ප.ව 12.00	පෙ.ව 8.30- ප.ව 12.00	ප.ව 1.00- ප.ව 5.00	පෙ.ව 8.30- ප.ව 12.00	පෙ.ව 8.30- ප.ව 12.00	පෙ.ව 8.30- ප.ව 12.00	පෙ.ව 8.30- ප.ව 12.00	ප.ව 1.00- ප.ව 5.00	පෙ.ව 8.30- ප.ව 12.00

සීමිත කාලයක් ඇති බැවින් අදම අනුමාන ප්‍රශ්ණ පත්‍ර සාකච්ඡා කිරීමට එකතු වන්න...

පසුගිය විභාග ප්‍රශ්ණ පත්‍ර සාකච්ඡා කෙරේ. පන්ති ගාස්තුව රු 2000/-

සජීවී පන්ති සහභාගී නොවිය හැකි සිසුන්ට Recording පහසුකම ලබාදේ

දමින්ද දිසානායක අධ්‍යාපන කේන්ද්‍රය

Whatsapp message හා දුරකථන මගින් විමසීම් සඳහා
076 79 15000
071 810 1600